Naam:

REKENEN

groep 1-2

Tel de munten bij elkaar op en zoek het juiste getal erbij.

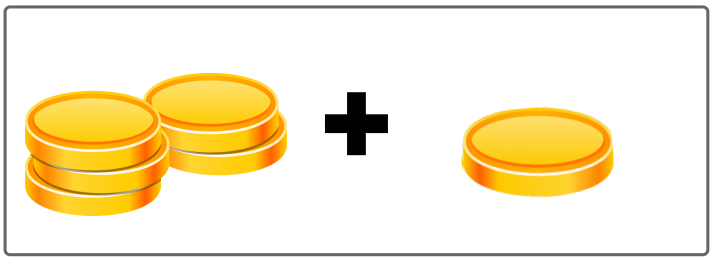

• • 3

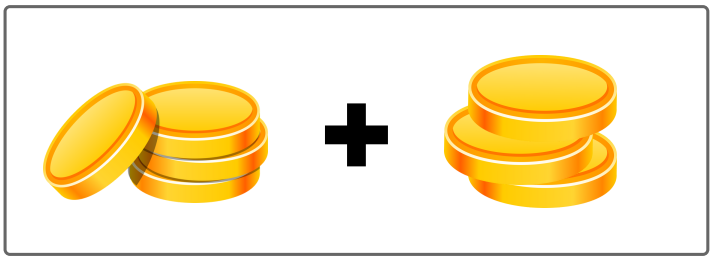

• • 9

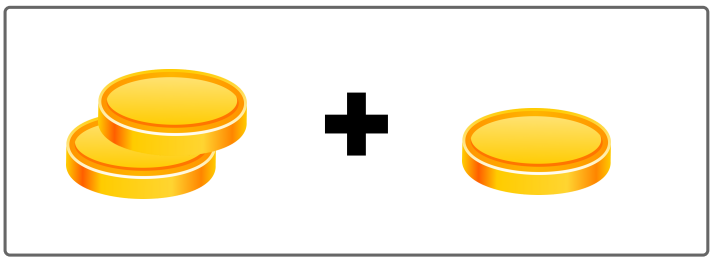

• • 2

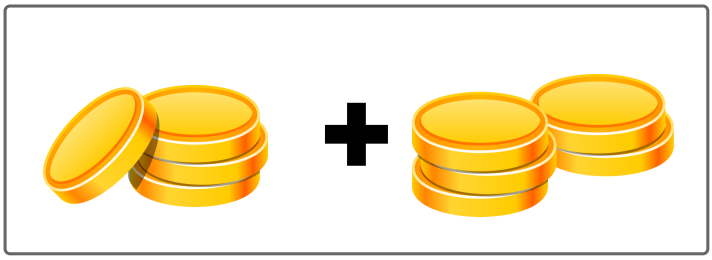

• • 6

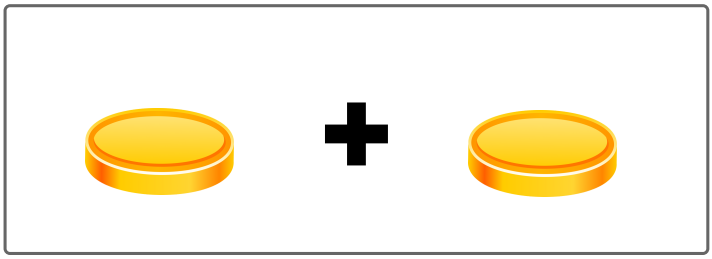

• • 7