Naam:

REKENEN

groep 1-2

Tel de plaatjes bij elkaar op en zoek het juiste getal erbij.

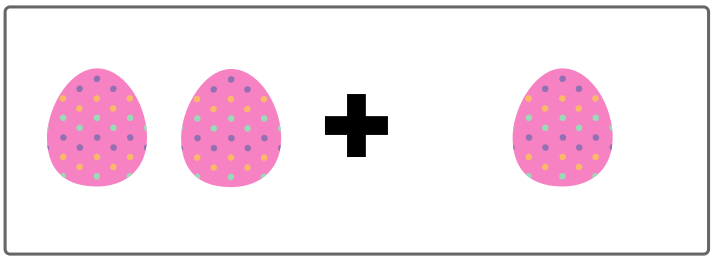

• 3

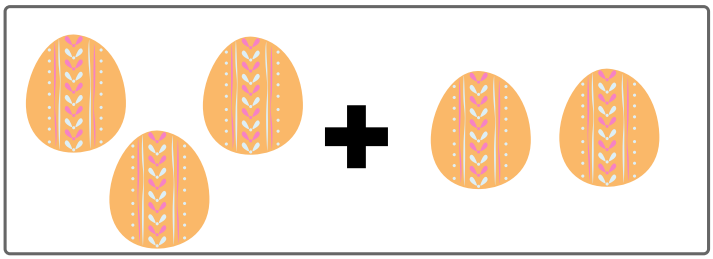

• 2

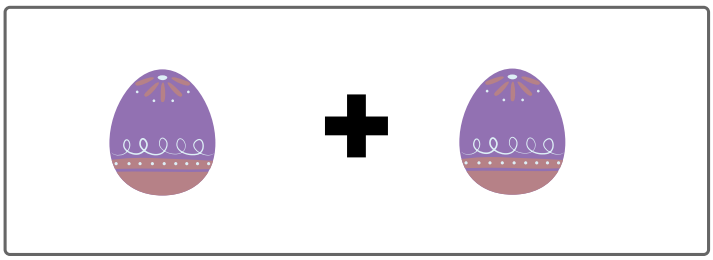

• 4

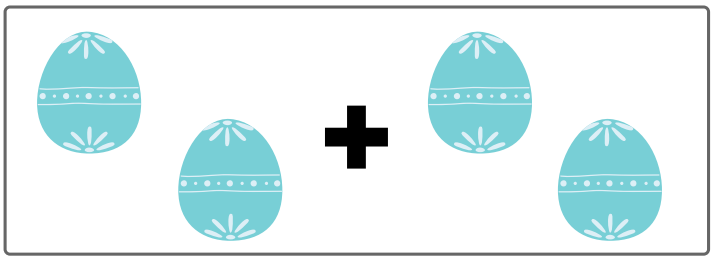

• 6

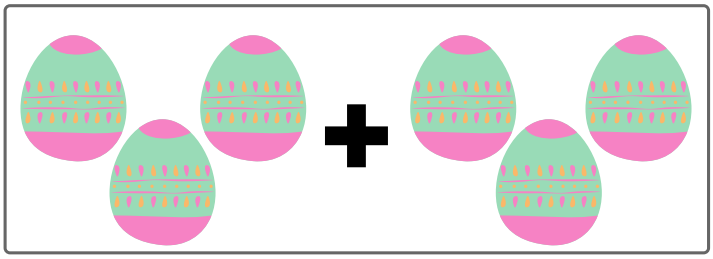

• 5