Naam:

REKENEN

groep 5

Teken de wijzers op de klok. Zet ze op dezelfde tijd als de digitale klok.

16:15

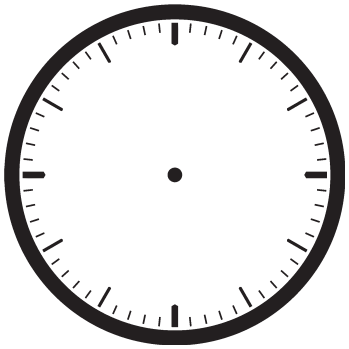

20:30

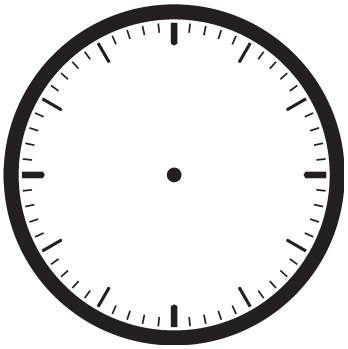

06:15

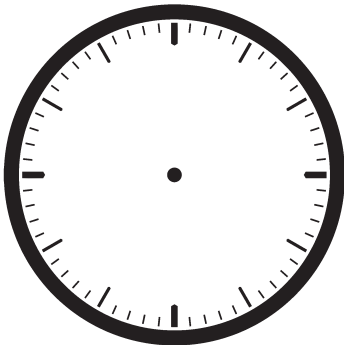

05:00

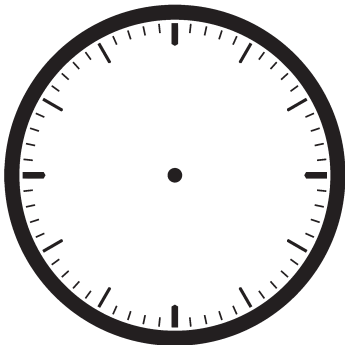

21:30

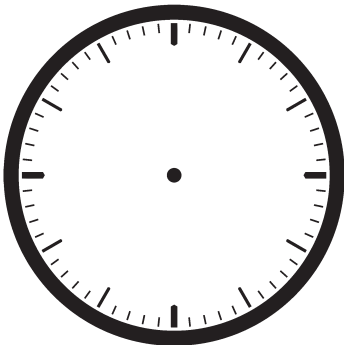

13:15

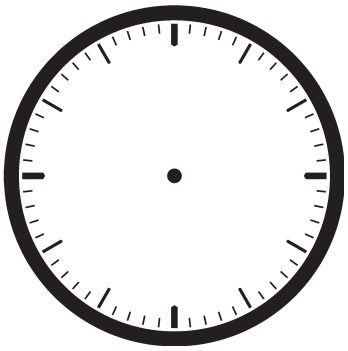

14:00

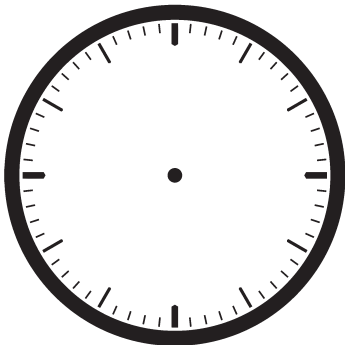

04:30

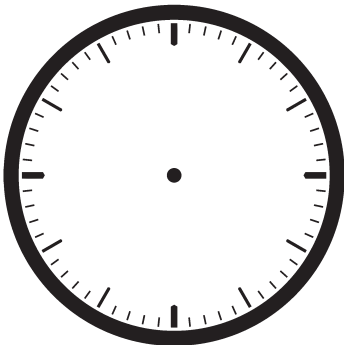

23:30

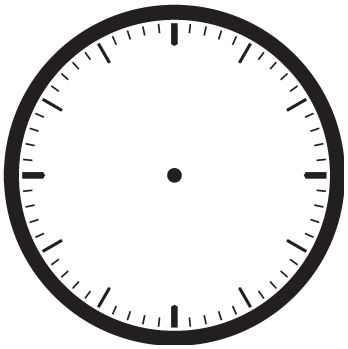