Naam:

REKENEN

groep 5

Teken de wijzers op de klok. Zet ze op dezelfde tijd als de digitale klok.

12:00

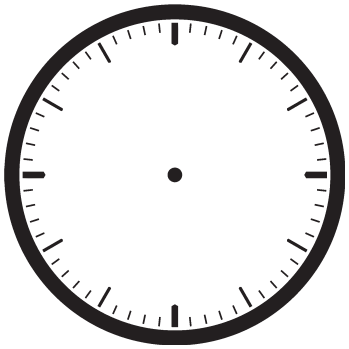

14:30

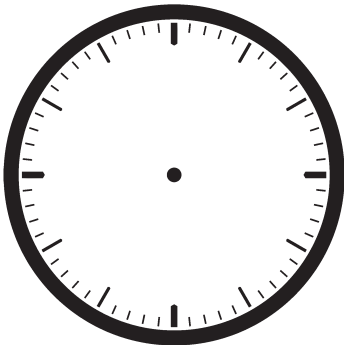

07:45

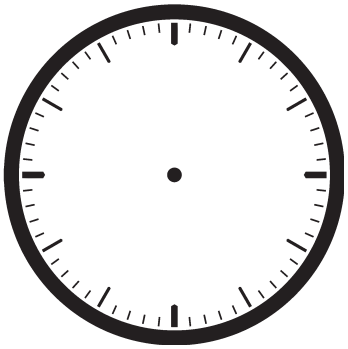

11:15

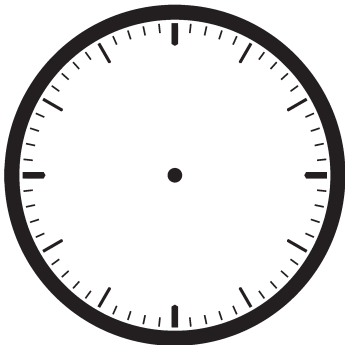

20:00

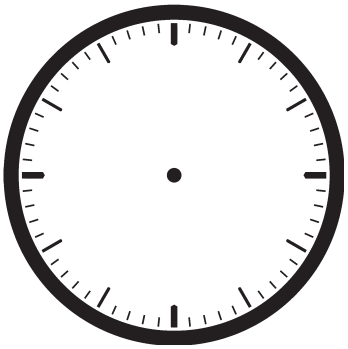

13:30

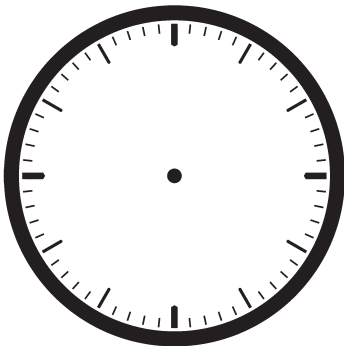

23:00

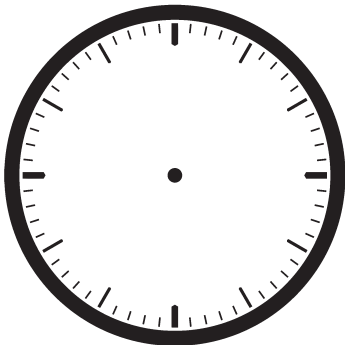

08:15

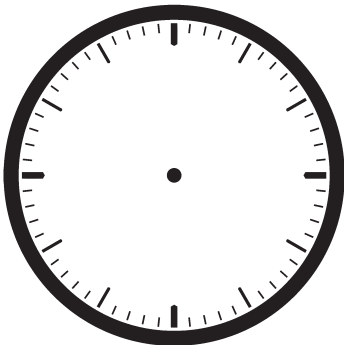

16:45

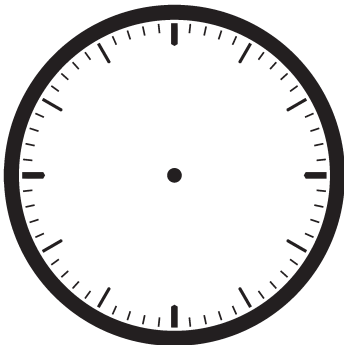