Naam:

REKENEN

groep 6

Teken de wijzers op de klok. Zet ze op dezelfde tijd als de digitale klok.

13:45

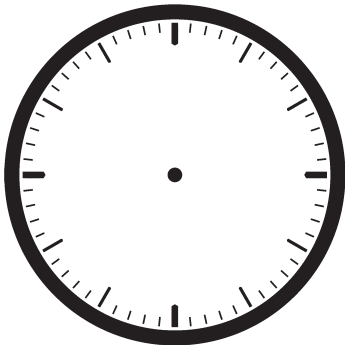

12:00

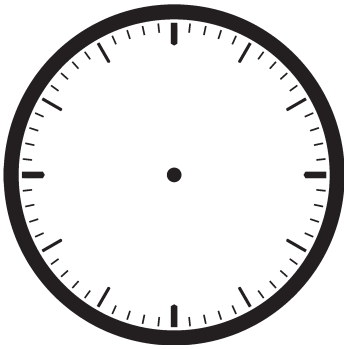

11:05

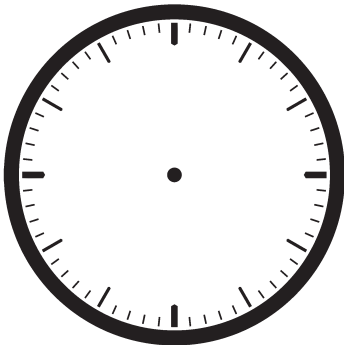

07:55

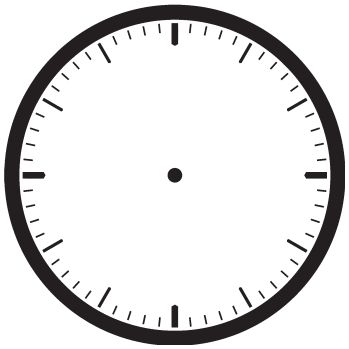

22:15

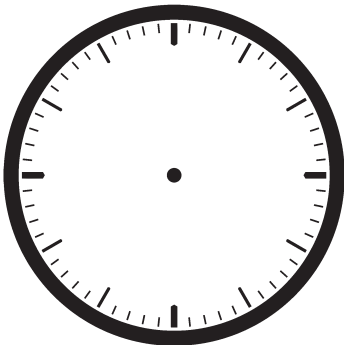

04:45

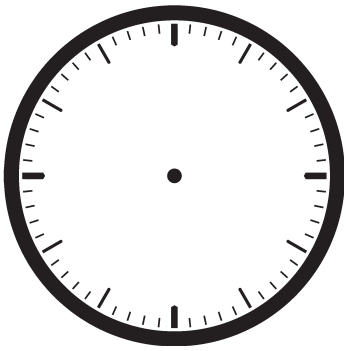

18:10

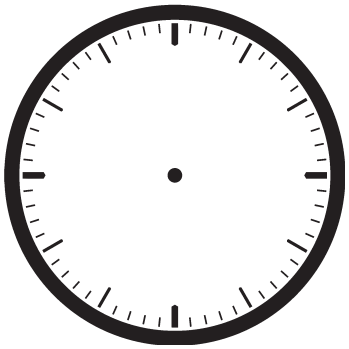

12:20

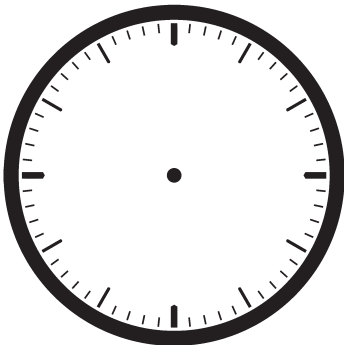

14:40

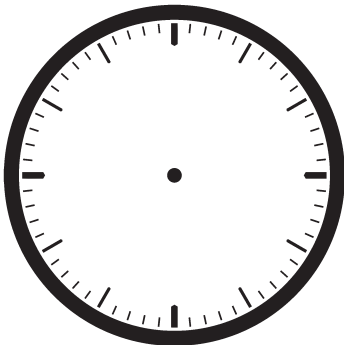