Naam:

REKENEN

groep 4

Teken de wijzers op de klok op de juiste plek.

3 uur

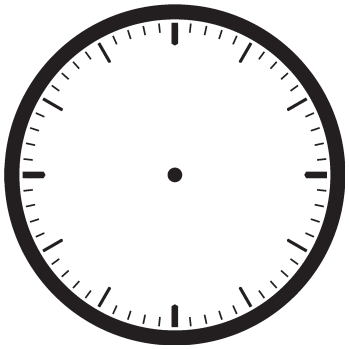

kwart voor 10

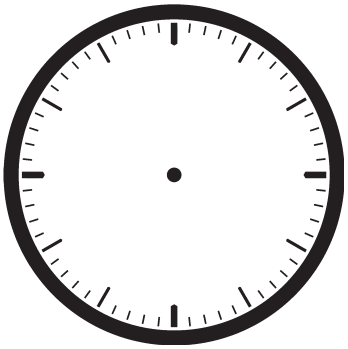

half 5

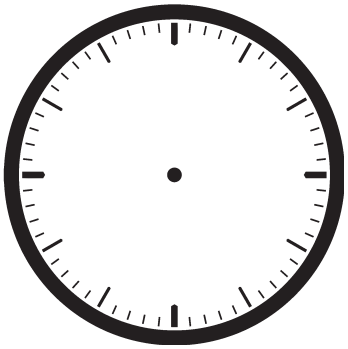

half 9

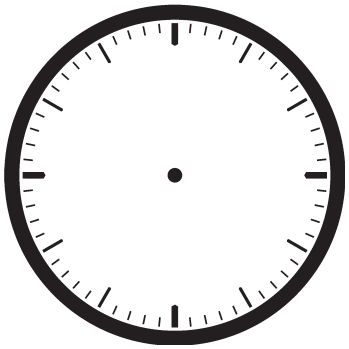

kwart over 11

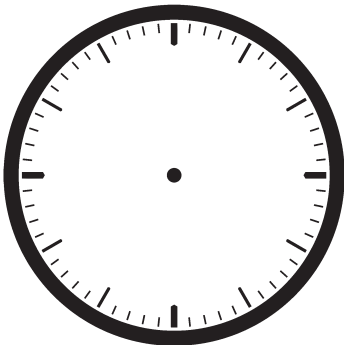

half 1

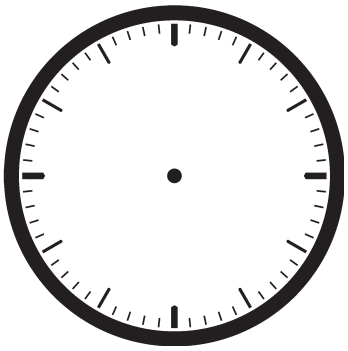

8 uur

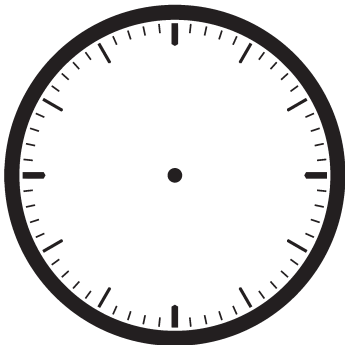

kwart over 2

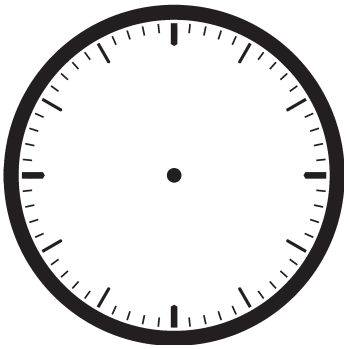

kwart over 9

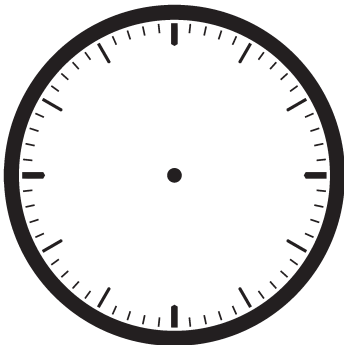