Naam:

REKENEN

groep 4

Teken de wijzers op de klok op de juiste plek.

8 uur	kwart over 4	12 uur
half 11	kwart voor 1	half 3
half 9	kwart over 7	kwart voor 6