Naam:

REKENEN

groep 4

Teken de wijzers op de klok op de juiste plek.

half 5

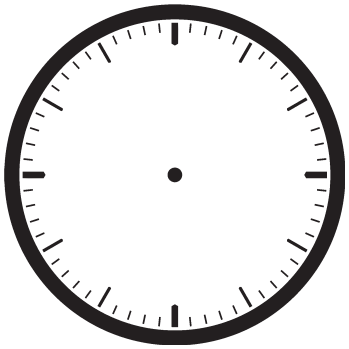

kwart over 8

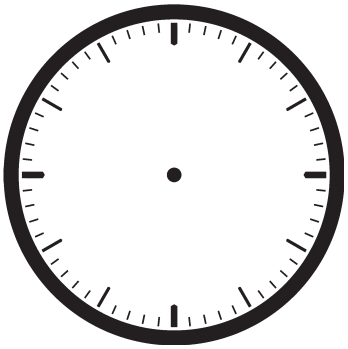

7 uur

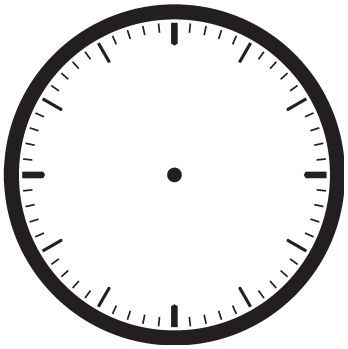

kwart voor 11

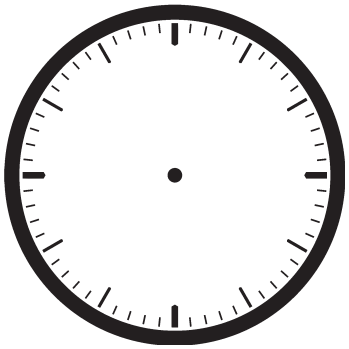

3 uur

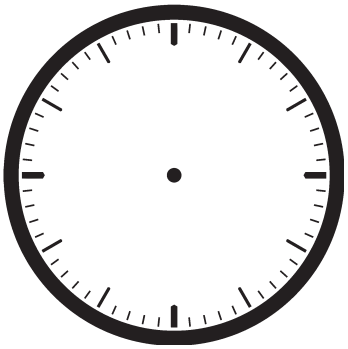

half 6

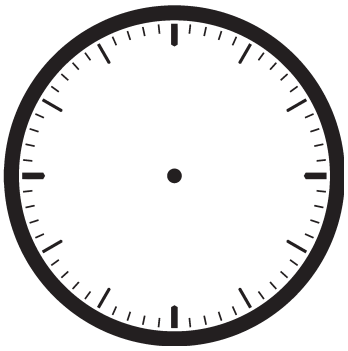

half 12

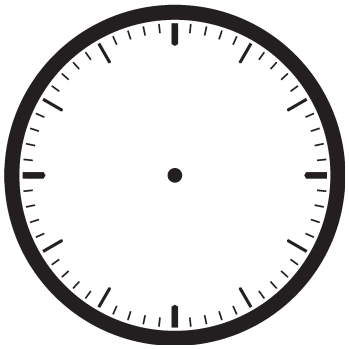

kwart over 9

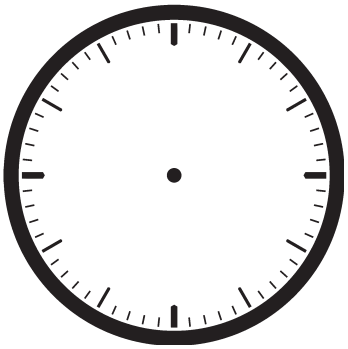

kwart voor 1

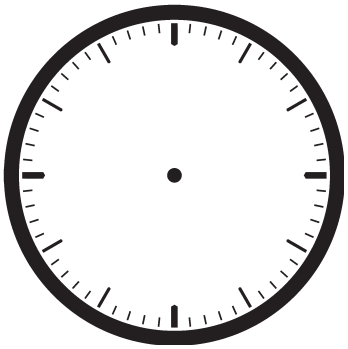