Naam:

REKENEN

groep 3

Maak de eraf sommen tot 20.

14 - 10 = ...
8 - 6 = ...
12 - 3 = ...

20 - 11 = ...
11 - 3 = ...
7 - 4 = ...

19 - 6 = ...
16 - 11 = ...
13 - 3 = ...