Naam:

REKENEN

groep 3

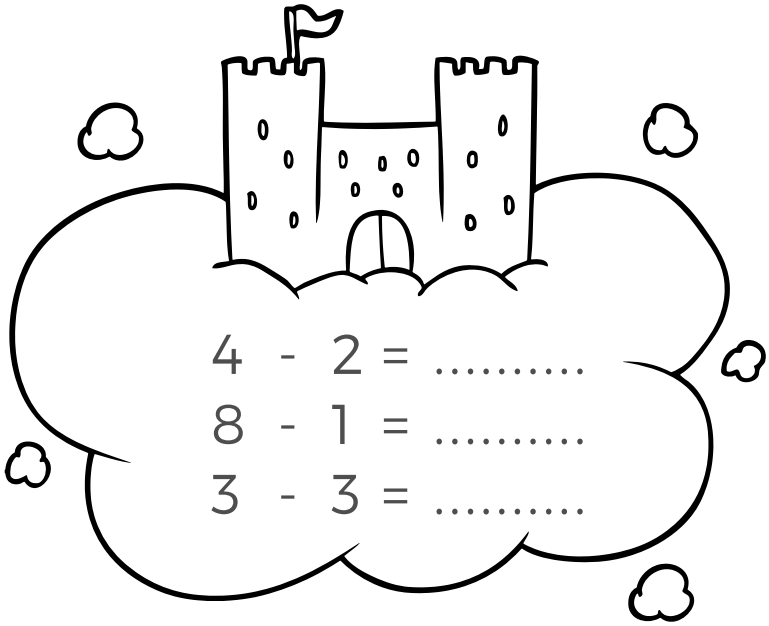

Maak de eraf sommen tot 10.

4 - 2 = ...
8 - 1 = ...
3 - 3 = ...

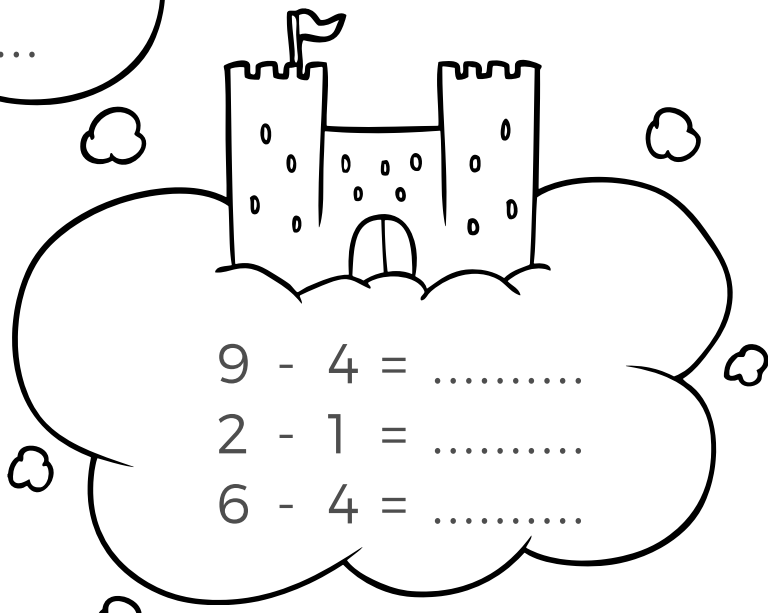

9 - 4 = ...
2 - 1 = ...
6 - 4 = ...

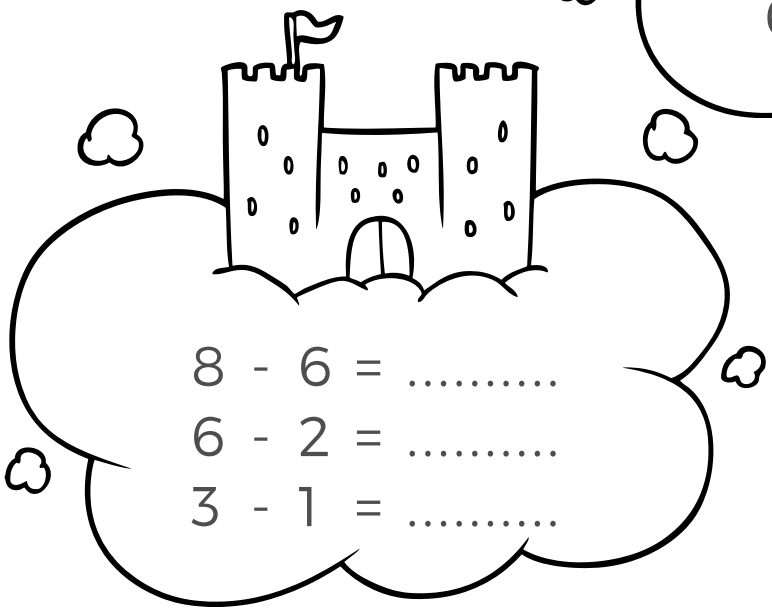

8 - 6 = ...
6 - 2 = ...
3 - 1 = ...